Semester 3 Assessment Review Worksheet 2015-2016

Math, KG2

TOPICS COVERED:

Counting up to 100.

Writing numbers up to 20.

Comparing (length, weight, sizes, positions and shapes).

Addition from 1 to 10.

Less than and greater than.

Note: **these are sample questions, however, you should practice, with your child, similar questions but with the rest of the material given.**

Patterning:

Question 1:

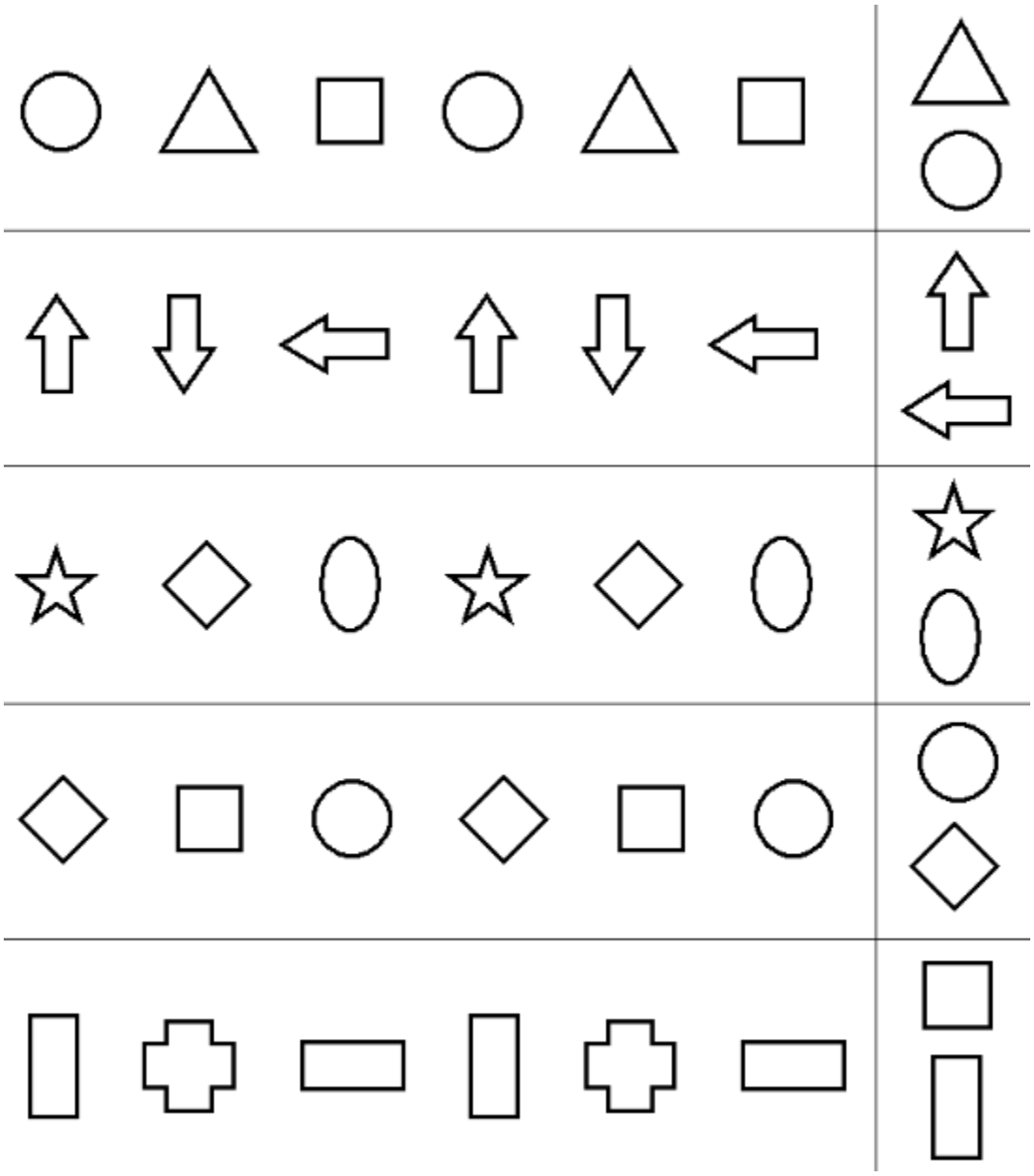

Look at the pattern in each row. Circle the shape that continues the pattern.

Question 2:

Write the number that comes after.

0	1	
8	9	
2	3	
6	7	
4	5	

Count and compare:

Question 3:

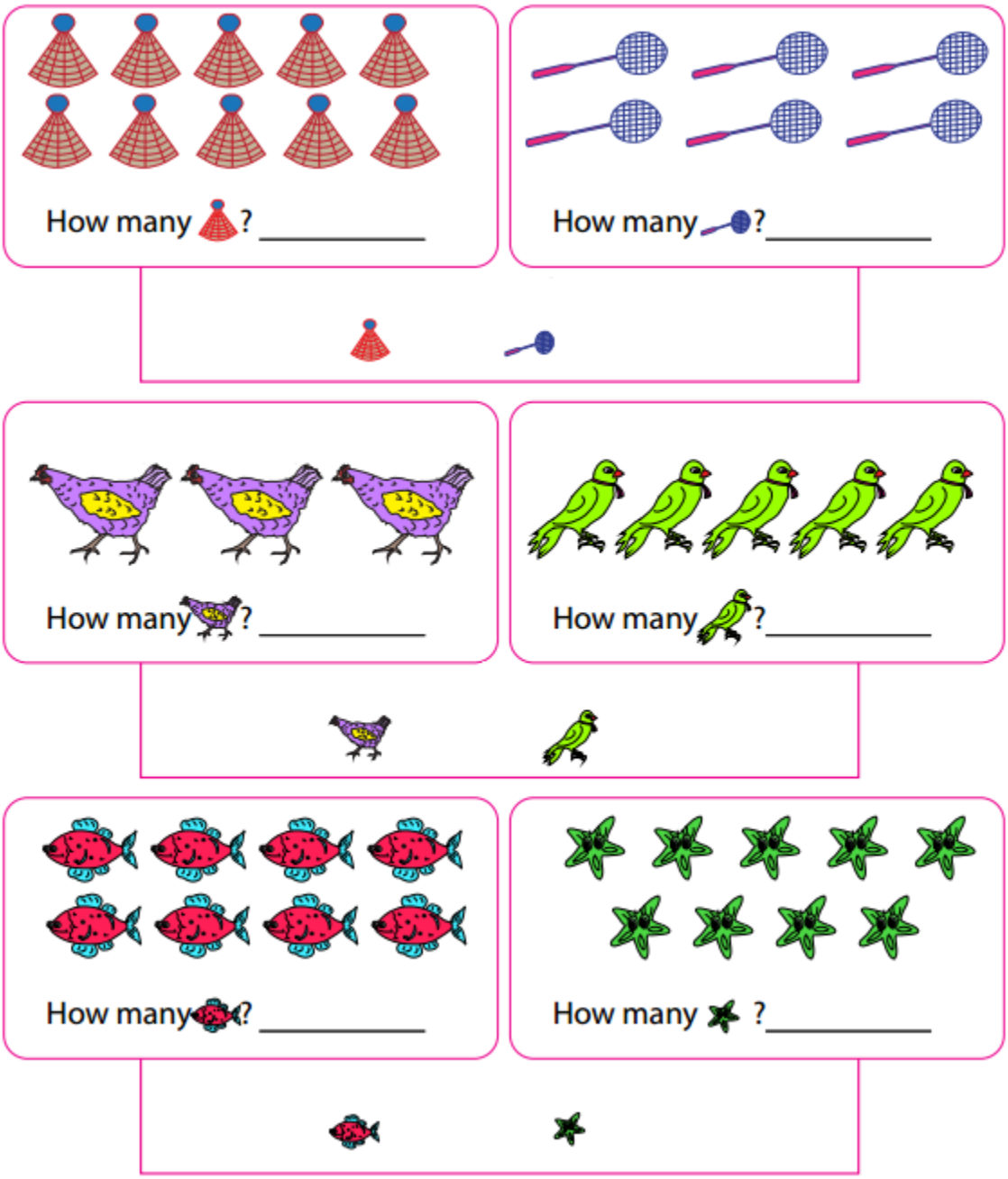

Count the pictures in each box, write the number, then circle the picture that is more, and cross out the picture that is less.

Question 4:

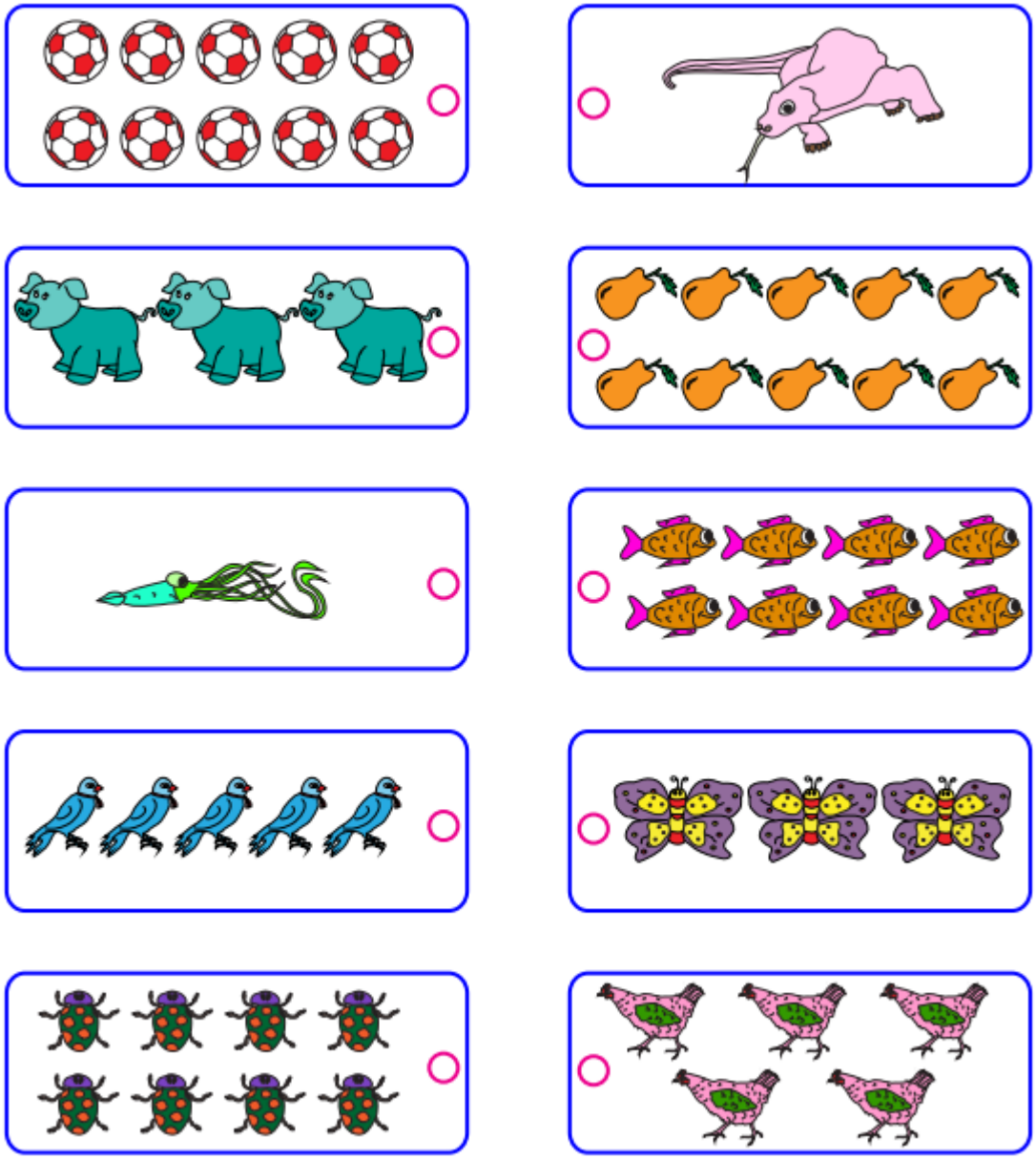

Count and match the equal groups.

Question 5:

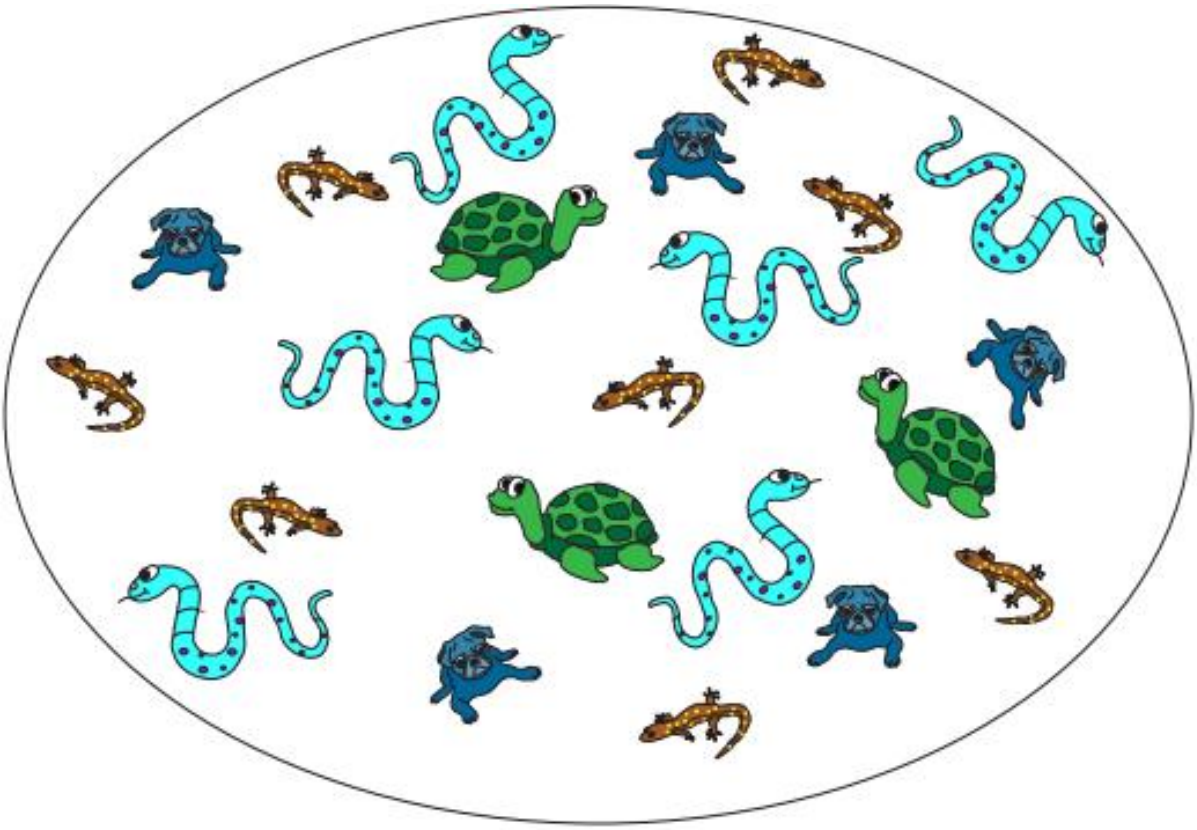

Count the animals, write the correct numbers and then compare!

How many ? _____ How many ? _____

How many ? _____ How many ? _____

Which has the most?

Which has the fewest?

Addition:

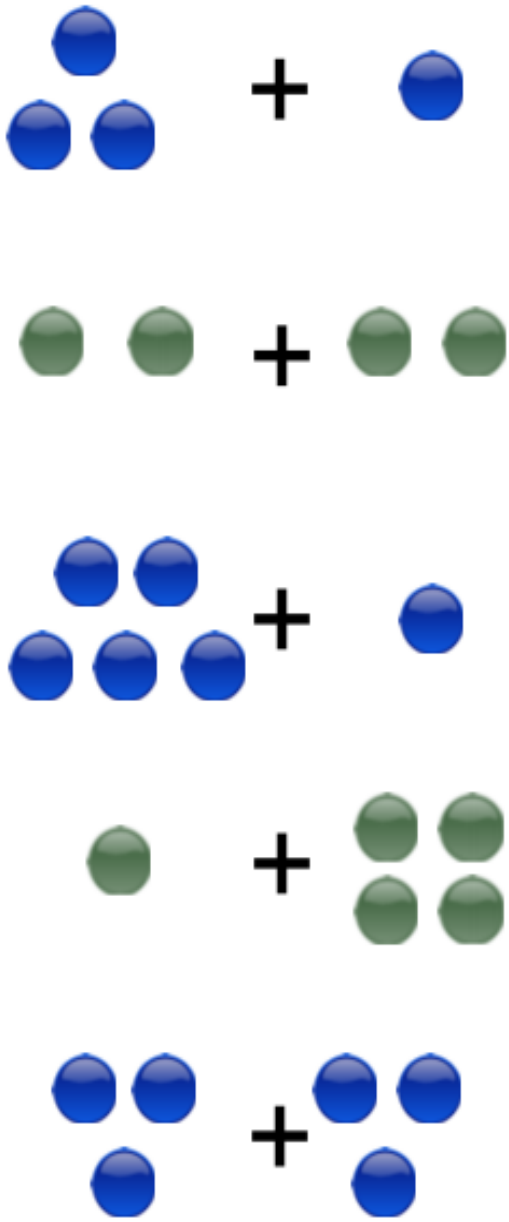

Count the circles, write the numbers, find the over all.

___ + ___ = ___

___ + ___ = ___

___ + ___ = ___

___ + ___ = ___

___ + ___ = ___

Question 6:

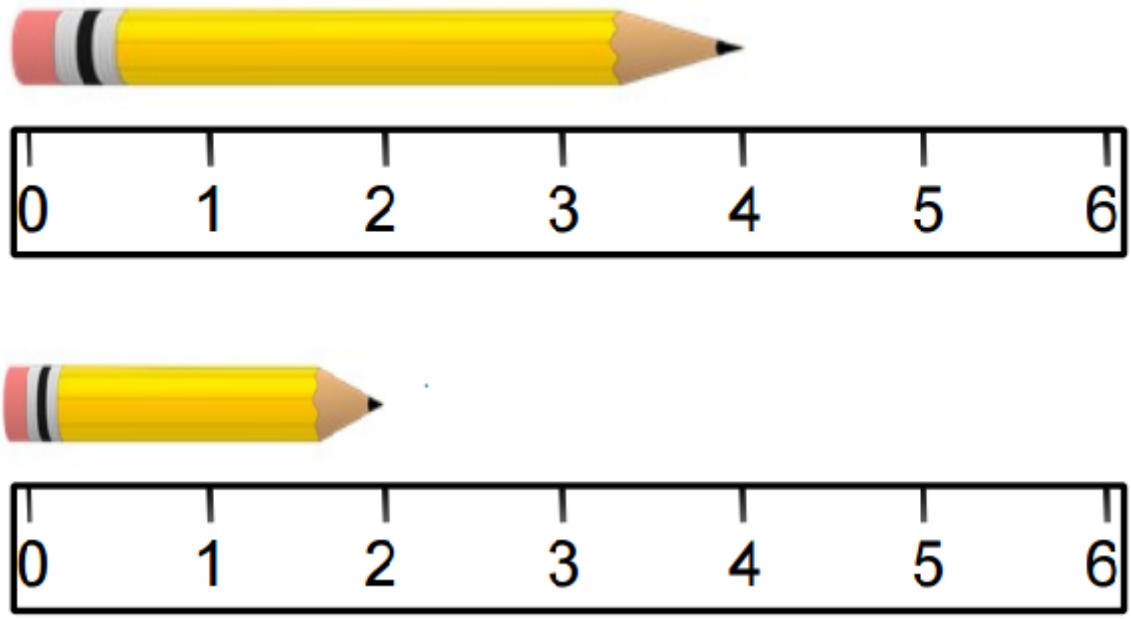

Circle the longer pencil, and cross out the shorter.

Question 7:

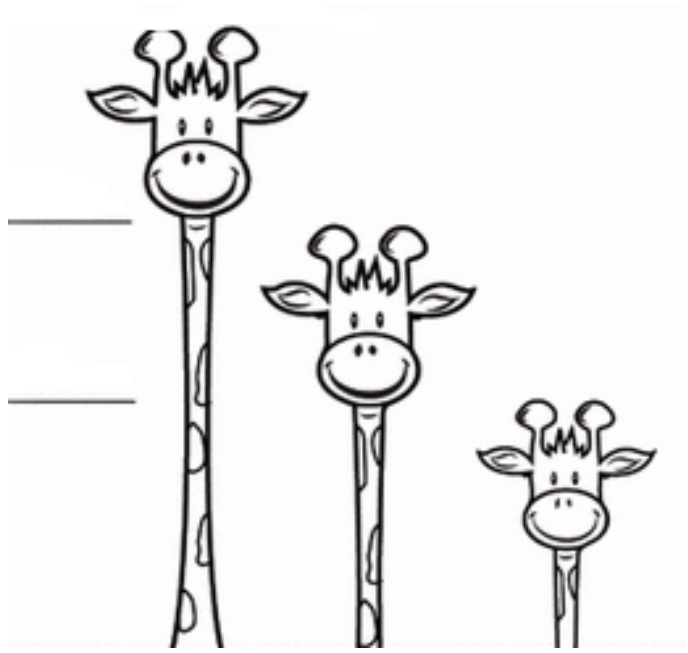

Circle the taller giraffe: